UNIT 3

Hair Types

In this unit you are going to learn about

- hair types
- hair colour
- parts and shapes of the face.

HAIR TYPES

Warm- up

Which celebrity has the most attractive hair style? Why?

_____

Because _____

Activity 1.a

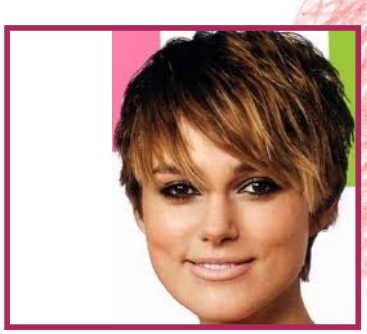

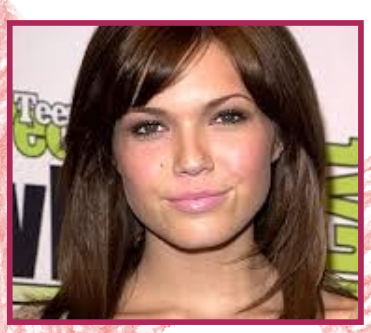

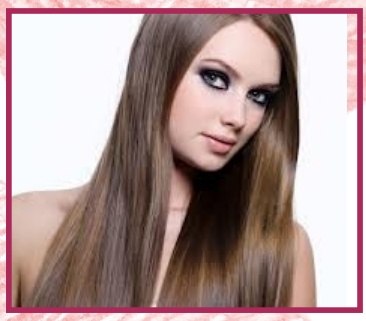

What length is the hair in the photos?

medium Length | long | short

_____ _____ _____

Activity 1.b

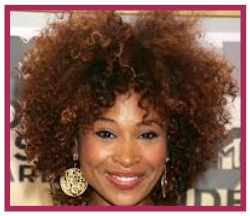

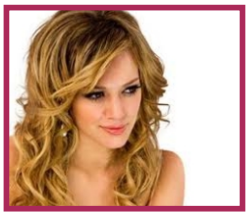

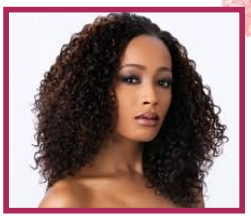

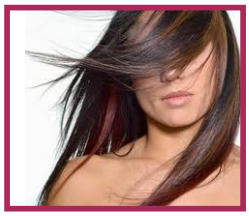

Match the following hair types with the words.

straight | kinky | curly | wavy

_____ _____ _____ _____

Activity 1.c

Now write the answers to these questions.

- What is your hair type? _____ .
- Which hair type do you think is the most difficult/easy to manage? _____
- Why? Because _____ .
- When you have finished, discuss your answers with your partner.

Activity 1.d

What colour is the hair in the photos?

blonde – highlights – light brown – auburn – brown – black

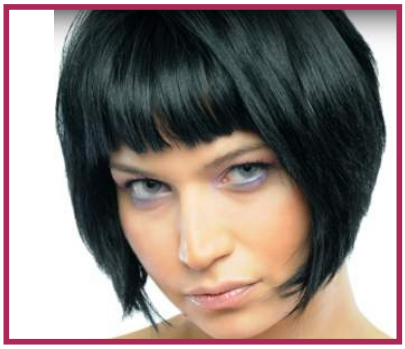

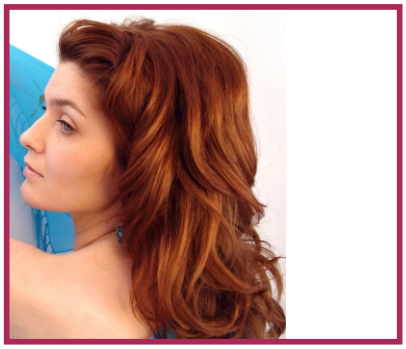

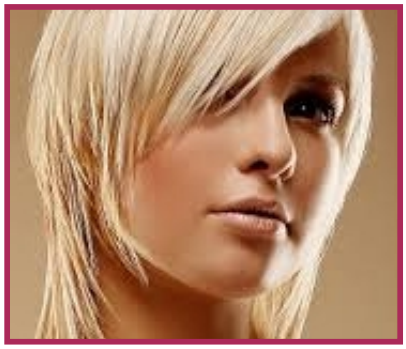

_____ _____ _____

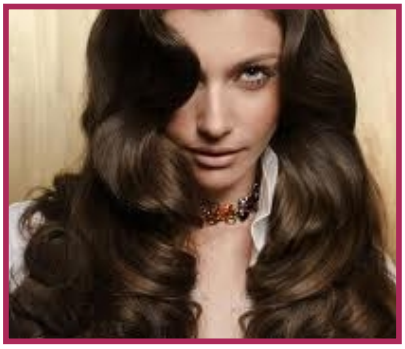

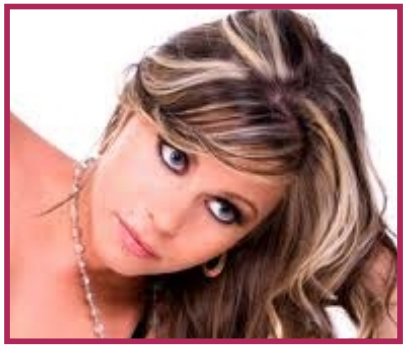

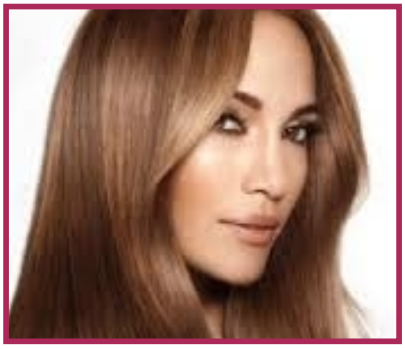

_____ _____ _____

Activity 1.e

Discuss the type of hair your friends or relatives have. Tell your partner. Use sentences like the example below.

Example: Ali: My mother's got short, brown, straight hair.

Elif: My best friend's got...

Activity 1.f

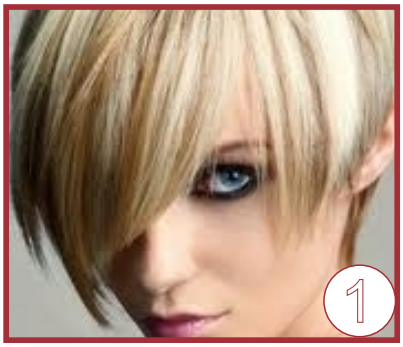

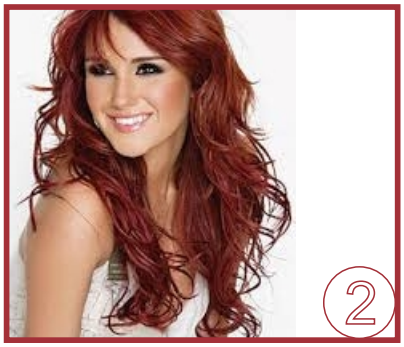

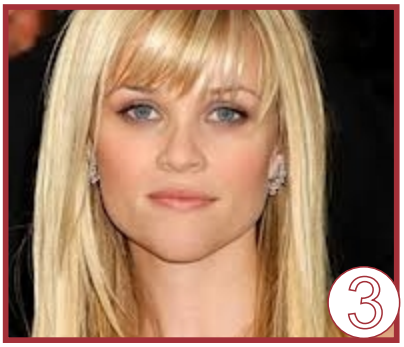

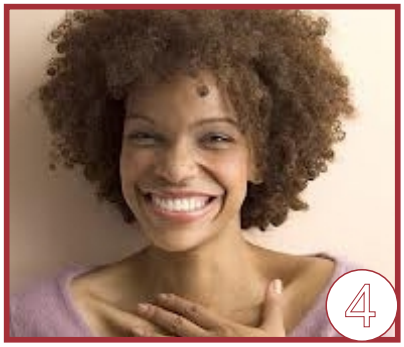

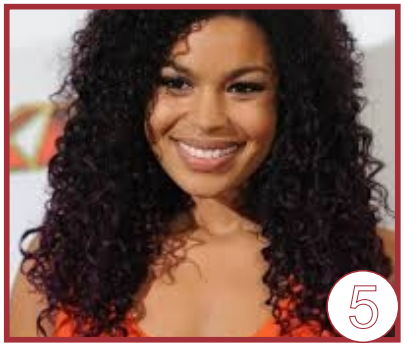

Look at the hair types in the photos below. In the space below each picture, describe each style using 'has got' and any of the words you have learned above.

1 **Example:** Suna's got short straight blonde hair.

2 *Umay's* _____

3 *Selen's* _____

4 *Necla's* _____

5 *Senem's* _____

Activity 1.g

First complete the following paragraph, using these words.

difficult type hair

_____ *does not only consist of* _____ *or colour. Some types of hair are easy to comb, some are* _____ *to comb.*

Now look at the words in the box below, showing different states of hair.

manageable = *kolay şekil alan*	**smooth** = *yumuşak*
radiant = *göz alıcı*	**normal** = *normal*
shiny = *parlak*	**dry** = *kuru*
frizzy = *kullanışlı*	**greasy** = *yağlı*

Activity 1.h

In groups discuss the type of hair you have. Tell each other your style, length and colour.

I've got _____ hair.

Activity 2

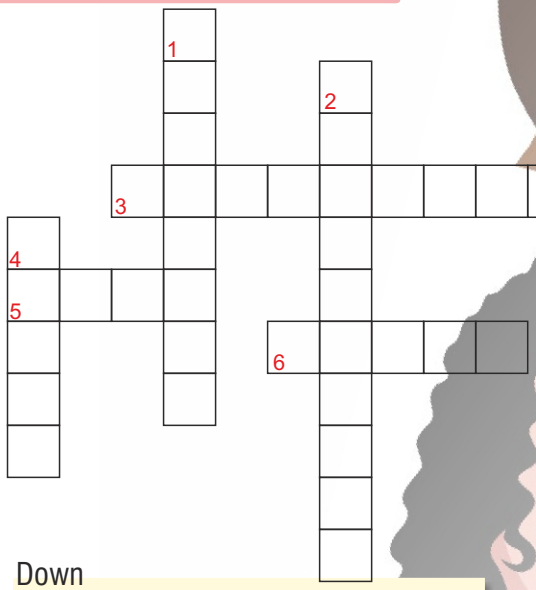

Find the hair types in the puzzle below.

Across

3. Hair that is easy to comb
5. Hair below shoulder length
6. Very curly and frizzy hair

Down

1. Hair that is not wavy or curly
2. Different layers of colour on hair
4. Darkest colour of hair

Activity 3.a

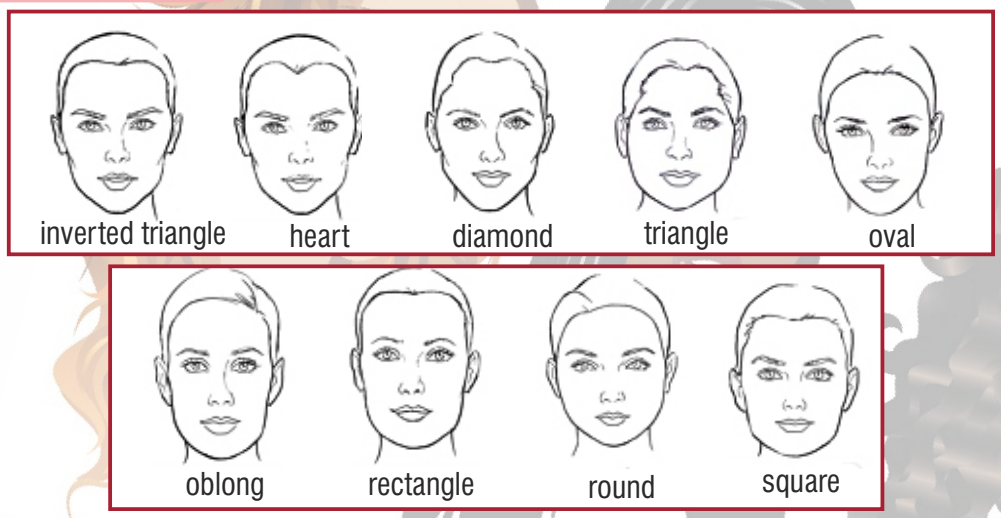

Face shapes and parts of the face.

- *Look at the facial shapes in the diagram above. What is your facial shape?* _____
- *And what is your partner's?* _____
- *Why is facial shape important in hairdressing? Discuss and make a note of your answer.*

_____

Activity 3.b

Discuss why facial shape is important in hairdressing?

Make notes. Then give feedback to your group.

_____

_____

Activity 3.c

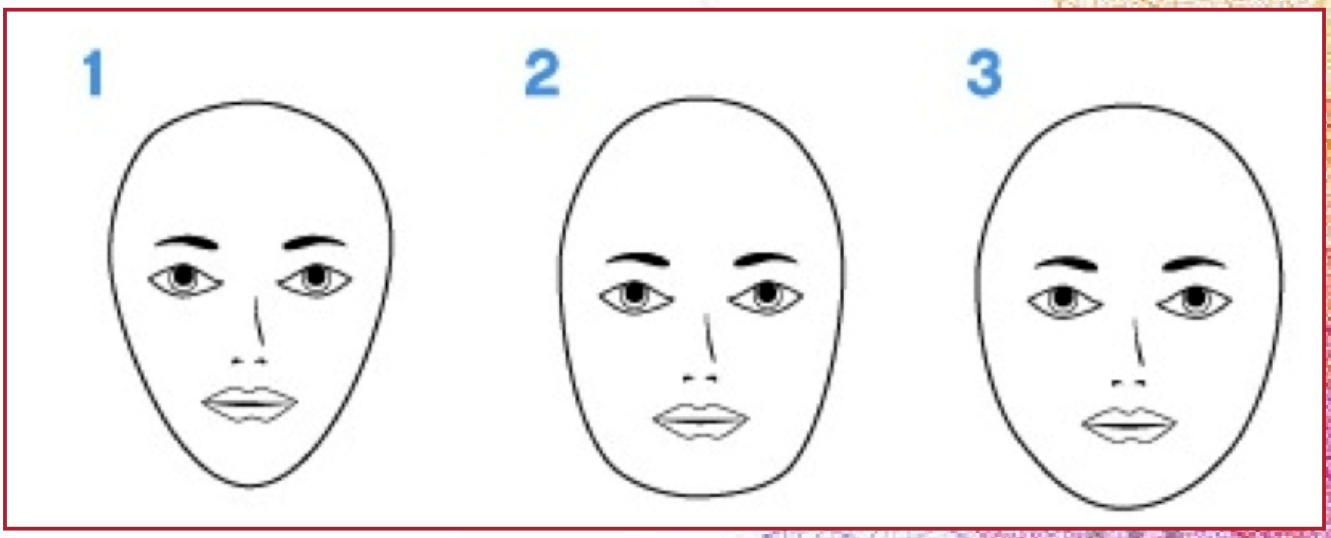

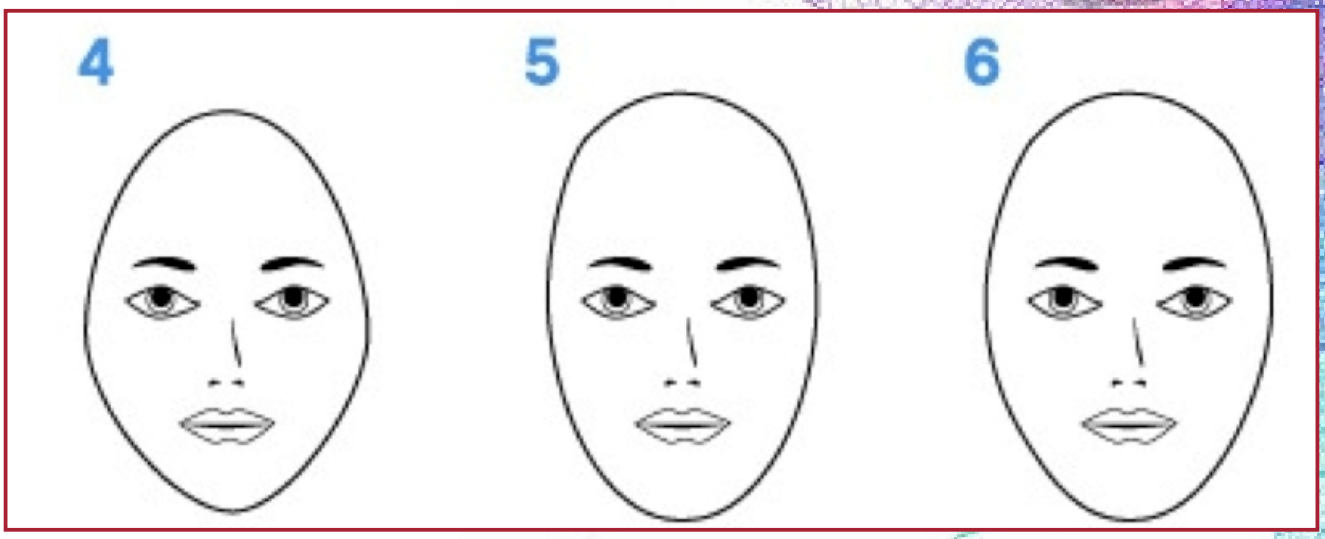

Write the names of the different facial shapes below.

1 _____ 3 _____ 5 _____

2 _____ 4 _____ 6 _____

PARTS OF THE FACE

Activity 3.d

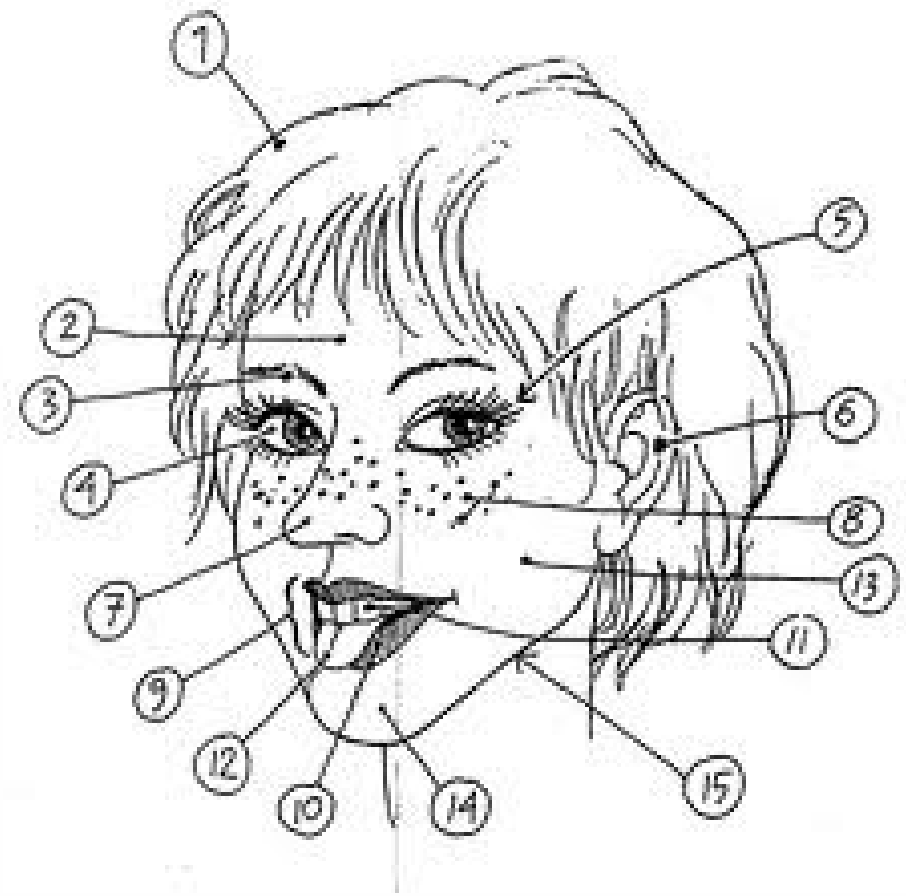

Look at the diagram below. Label all the parts that you know.

Activity 3.e

Now share your answers and fill in any missing ones.

Activity 6

Circle the names of fifteen parts of the face in the puzzle. You can read from left to right(→),from right to left(←), from top to bottom(↓), from bottom to top(↑), and diagonally.(↗) (↖), (↘),(↙). One has been done for you.

cheek chin lip earlobe mouth nose eye eyebrows

forehead hair temple ear eyelash nostril jaw

b	d	o	s	h	y	u	d	z	e	e	t	e	w	n
s	w	o	r	b	e	y	e	a	b	s	y	p	l	i
s	t	d	p	q	y	v	j	o	e	o	o	v	i	h
e	f	e	n	f	e	y	l	c	m	h	w	n	r	c
r	a	w	m	g	n	r	z	l	k	p	e	j	t	s
q	a	r	w	p	a	e	t	p	y	y	q	r	s	m
u	z	w	w	e	l	c	l	i	p	d	y	k	o	f
j	a	v	l	n	h	e	m	o	x	c	y	m	n	f
j	b	o	g	e	t	v	o	o	m	i	k	e	x	o
o	q	c	e	u	x	p	u	r	i	a	h	g	h	m
q	a	k	j	k	y	h	t	l	y	e	f	y	v	u
e	y	e	l	a	s	h	h	w	w	r	k	p	b	w
o	e	m	l	q	t	r	m	b	h	t	l	v	g	j
e	b	n	d	t	c	j	b	v	p	a	o	a	d	h